Redistributing Fractions

Name:

Solve each problem.

1)

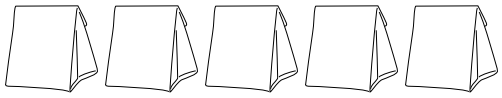

The bags of candy below are fractions of a pound.

$\frac{4}{5}$ $\frac{2}{5}$ $\frac{1}{5}$ $\frac{3}{5}$ $\frac{3}{5}$

If you were to redistribute the candy so that each bag had the same amount, how much would be in each?

2)

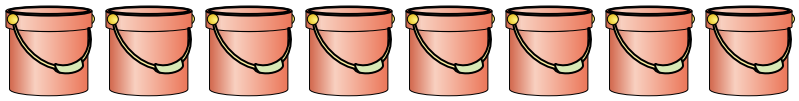

The buckets below are filled partially with sand.

$\frac{2}{4}$ $\frac{2}{4}$ $\frac{3}{4}$ $\frac{1}{4}$ $\frac{3}{4}$ $\frac{2}{4}$ $\frac{2}{4}$ $\frac{1}{4}$

If you wanted to make it so each bucket had the same amount, how much would each bucket be filled?

3)

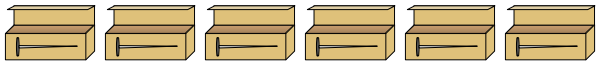

A builder had several boxes of nails that were partially full.

$\frac{5}{7}$ $\frac{1}{7}$ $\frac{1}{7}$ $\frac{6}{7}$ $\frac{3}{7}$ $\frac{4}{7}$

If he reorganized the nails so each box had the same quantity, how full would each box be?

4)

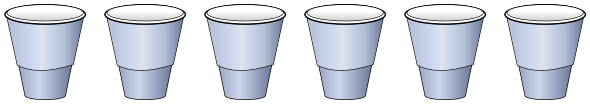

At a party, cups were filled with different amounts of soda.

$\frac{3}{8}$ $\frac{6}{8}$ $\frac{2}{8}$ $\frac{6}{8}$ $\frac{6}{8}$ $\frac{1}{8}$

If the soda had been poured into the cups evenly, how much would be in each cup?

5)

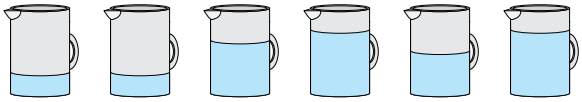

The pitchers below have different amounts of water in them.

$\frac{2}{8}$ $\frac{2}{8}$ $\frac{5}{8}$ $\frac{6}{8}$ $\frac{4}{8}$ $\frac{6}{8}$

If you were to redistribute the water so that each pitcher had the same amount, how much would be in each?

Answers

1. _____
2. _____
3. _____
4. _____
5. _____

Redistributing Fractions

Name: **Answer Key**

Solve each problem.

1)

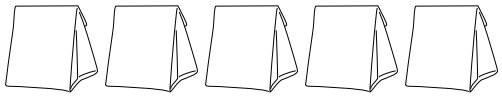

The bags of candy below are fractions of a pound.

$\frac{4}{5}$ $\frac{2}{5}$ $\frac{1}{5}$ $\frac{3}{5}$ $\frac{3}{5}$

If you were to redistribute the candy so that each bag had the same amount, how much would be in each?

2)

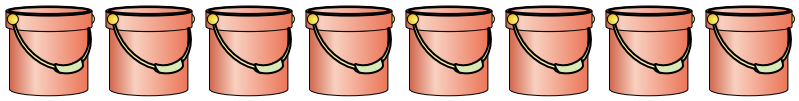

The buckets below are filled partially with sand.

$\frac{2}{4}$ $\frac{2}{4}$ $\frac{3}{4}$ $\frac{1}{4}$ $\frac{3}{4}$ $\frac{2}{4}$ $\frac{2}{4}$ $\frac{1}{4}$

If you wanted to make it so each bucket had the same amount, how much would each bucket be filled?

3)

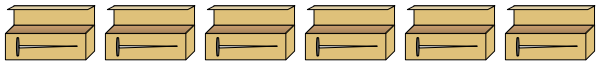

A builder had several boxes of nails that were partially full.

$\frac{5}{7}$ $\frac{1}{7}$ $\frac{1}{7}$ $\frac{6}{7}$ $\frac{3}{7}$ $\frac{4}{7}$

If he reorganized the nails so each box had the same quantity, how full would each box be?

4)

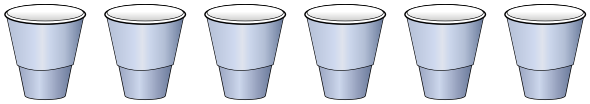

At a party, cups were filled with different amounts of soda.

$\frac{3}{8}$ $\frac{6}{8}$ $\frac{2}{8}$ $\frac{6}{8}$ $\frac{6}{8}$ $\frac{1}{8}$

If the soda had been poured into the cups evenly, how much would be in each cup?

5)

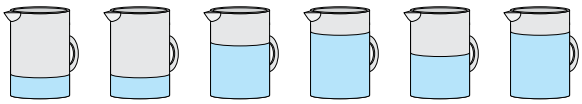

The pitchers below have different amounts of water in them.

$\frac{2}{8}$ $\frac{2}{8}$ $\frac{5}{8}$ $\frac{6}{8}$ $\frac{4}{8}$ $\frac{6}{8}$

If you were to redistribute the water so that each pitcher had the same amount, how much would be in each?

Answers

1. $\frac{13}{25}$
2. $\frac{16}{32} = \frac{1}{2}$
3. $\frac{20}{42} = \frac{10}{21}$
4. $\frac{24}{48} = \frac{1}{2}$
5. $\frac{25}{48}$